Timester Challenge

Inequalities

List all possible integer values for $3 \leq x < 7$ Bronze	Express the solution set for $x < 2$ on the number line. 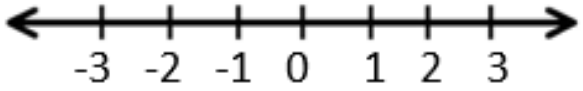 Silver	Represent the solution set as an inequality. 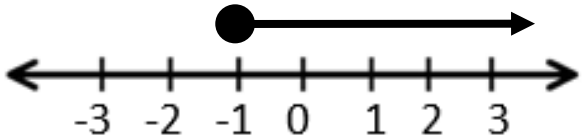 Gold
List all possible integer values for $-3 < x \leq 2$ Bronze	Express the solution set for $-1 \leq x < 3$ on the number line. 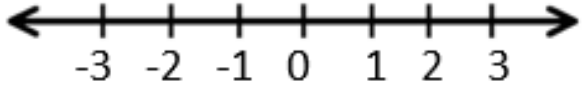 Silver	Represent the solution set as an inequality. 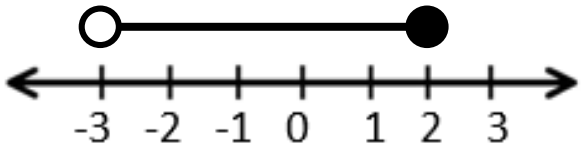 Gold

Timester Challenge

Inequalities

Answers

List all possible integer values for $3 \leq x < 7$ $3, 4, 5, 6$ Bronze	Express the solution set for $x < 2$ on the number line. 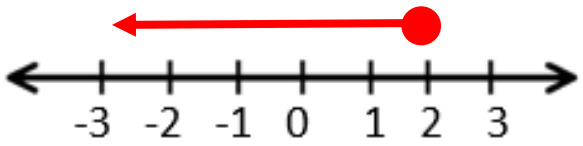 Silver	Represent the solution set as an inequality. $x \geq -1$ 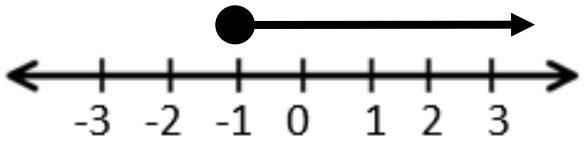 Gold
List all possible integer values for $-3 < x \leq 2$ $-2, -1, 0, 1, 2$ Bronze	Express the solution set for $-1 \leq x < 3$ on the number line. 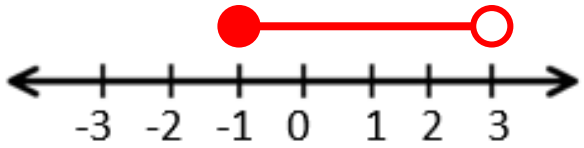 Silver	Represent the solution set as an inequality. $-3 < x \leq 2$ 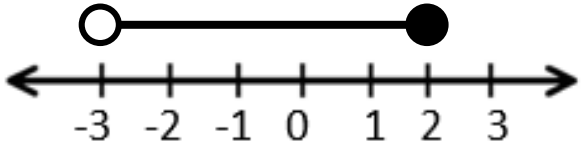 Gold